267359 Ma KS1 L2.qxp 6/11/06 3:39 pm Page 1

Key stage 1

Mathematics booklet

2007

Name

Score

Level and grade

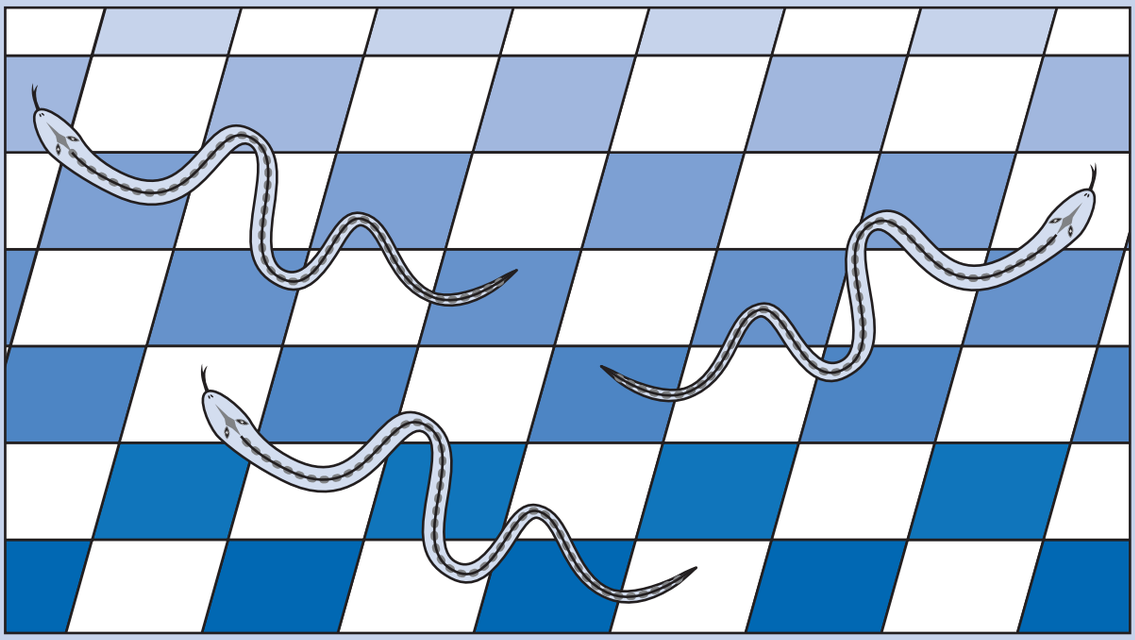

Level 2

267359 Ma KS1 L2.qxp 6/11/06 3:39 pm Page 2

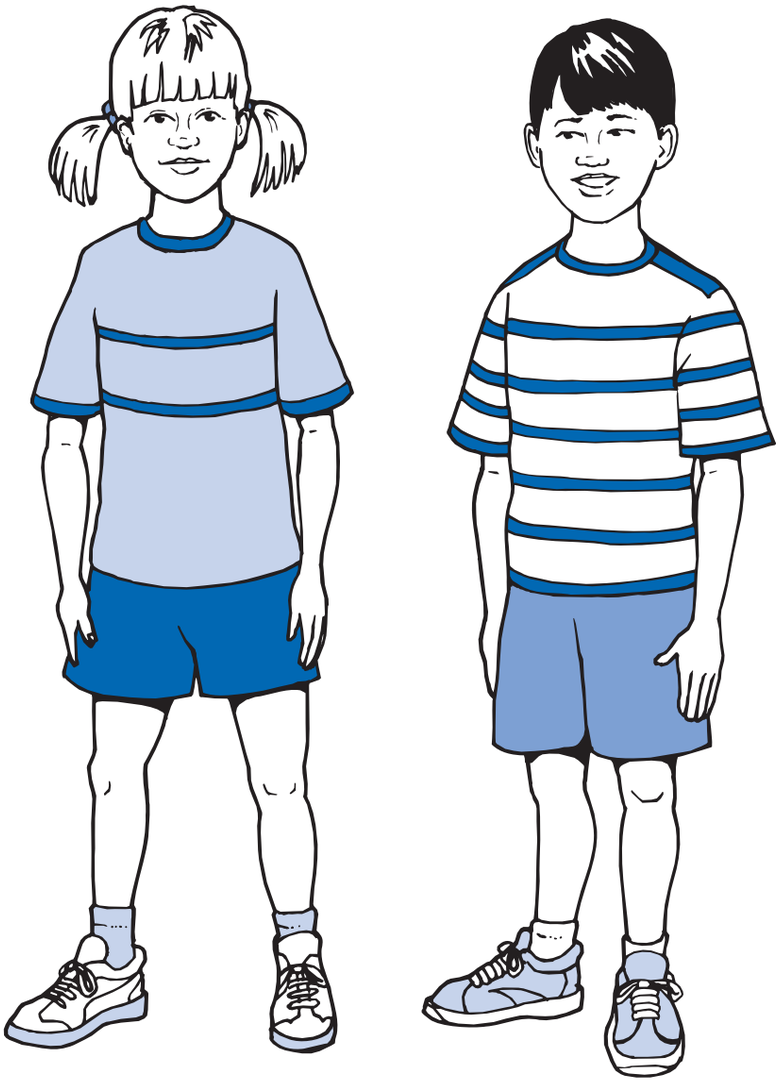

Anna Lee

267359 Ma KS1 L2.qxp 6/11/06 3:39 pm Page 3

Practice question

a

b

267359 Ma KS1 L2.qxp 6/11/06 3:39 pm Page 4

2

pentagon

rectangle

triangle

square

C

267359 Ma KS1 L2.qxp 6/11/06 3:39 pm Page 5

3

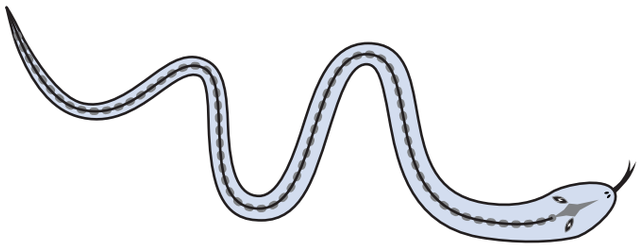

children

d

4

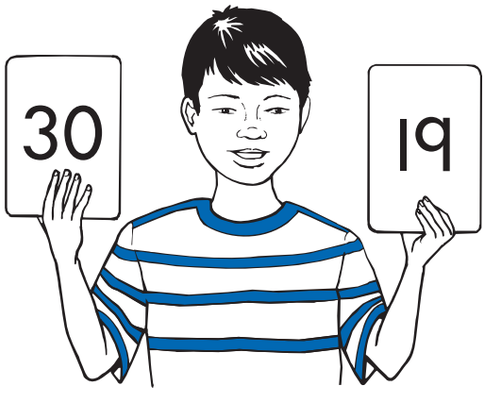

e

267359 Ma KS1 L2.qxp 6/11/06 3:39 pm Page 6

5

1 metre

1 centimetre

1 kilogram

1 litre

f

267359 Ma KS1 L2.qxp 6/11/06 3:39 pm Page 7

Practice question

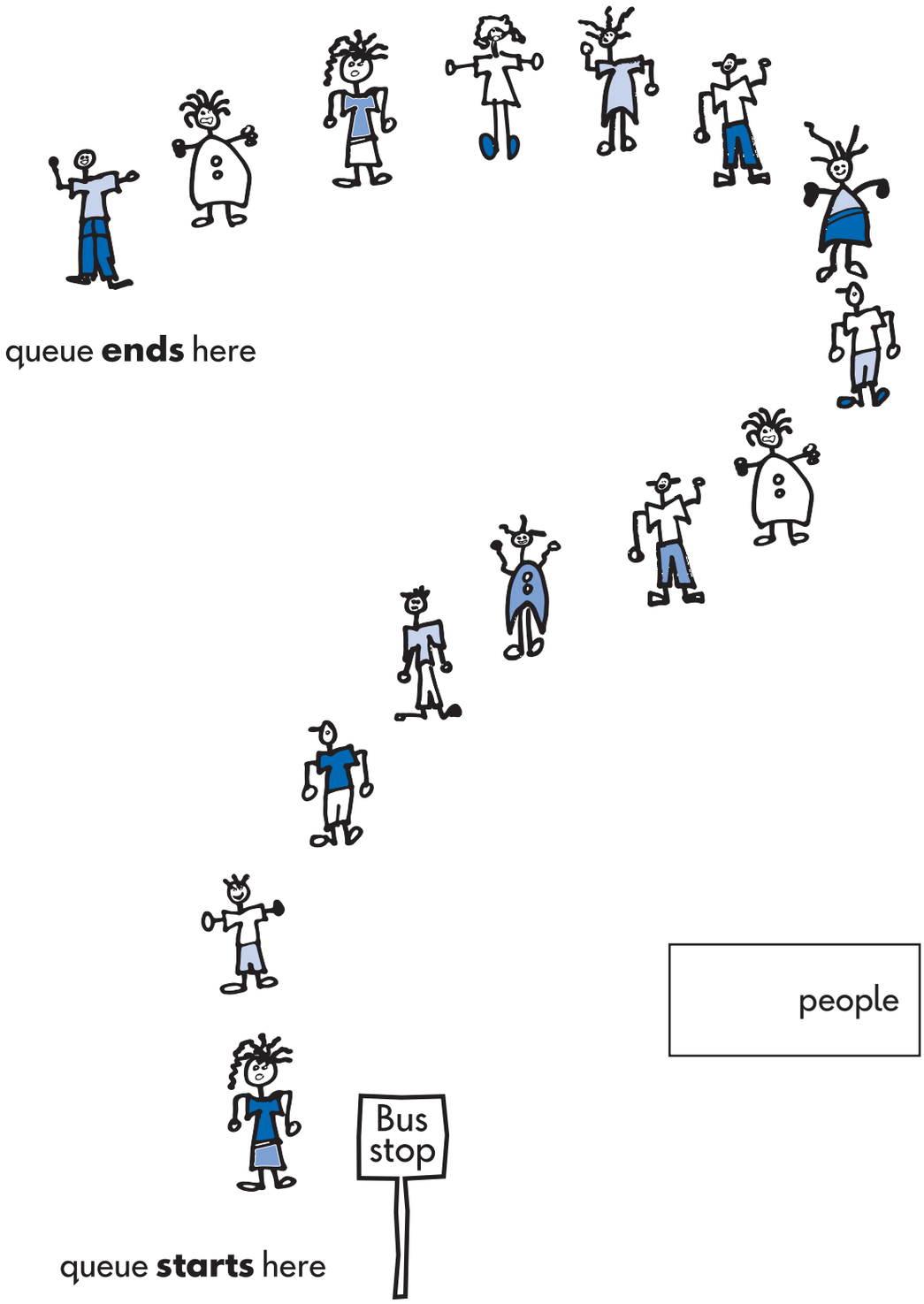

How many people are in this queue?

people

267359 Ma KS1 L2.qxp 6/11/06 3:39 pm Page 8

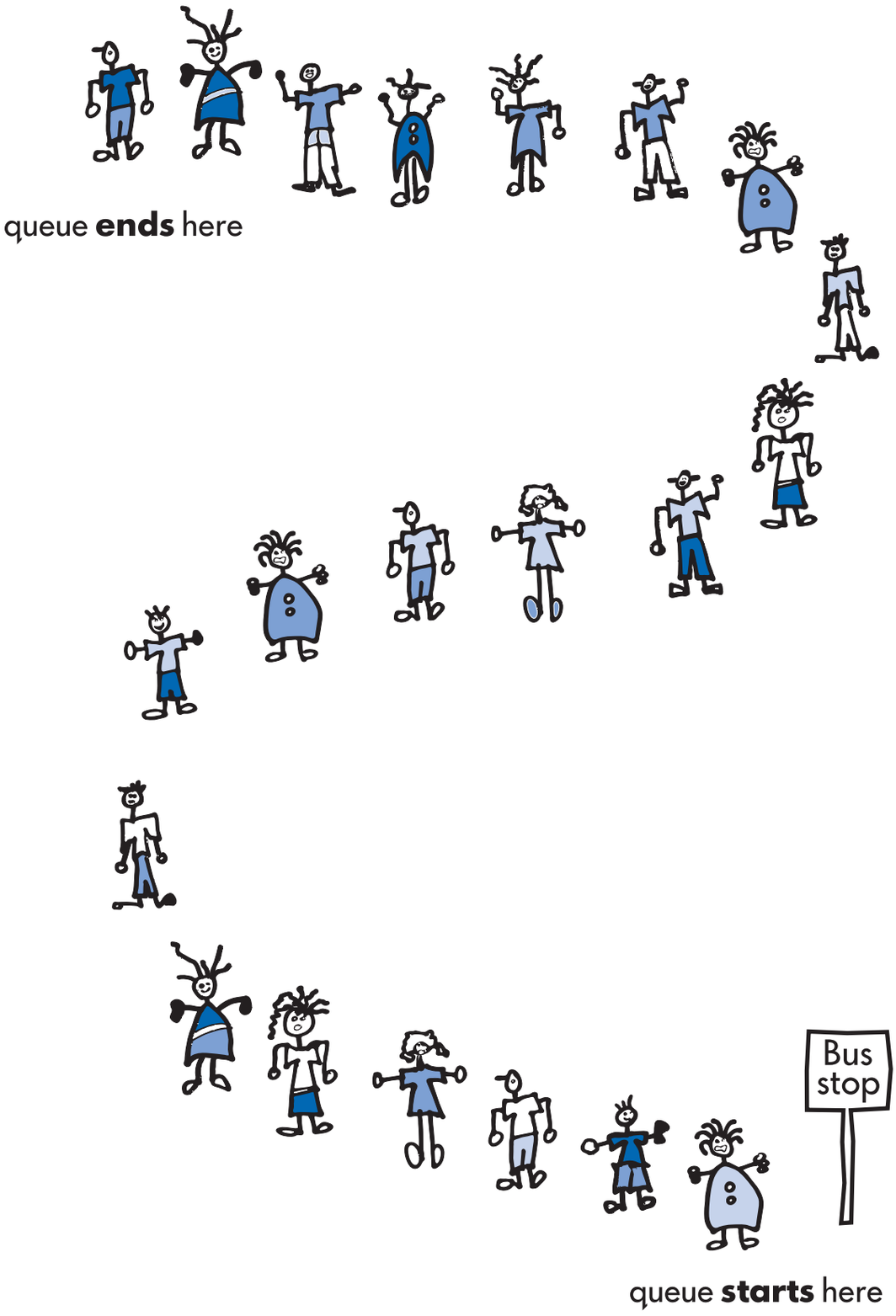

6 Draw a ring around the person who is **11th** in the queue.

267359 Ma KS1 L2.qxp 6/11/06 3:39 pm Page 9

7 Write the answer.

$$7 + 5 + 7 =$$

8 Look at these signs.

+ = −

Write a sign in each box to make this correct.

18 ☐ 7 ☐ 11

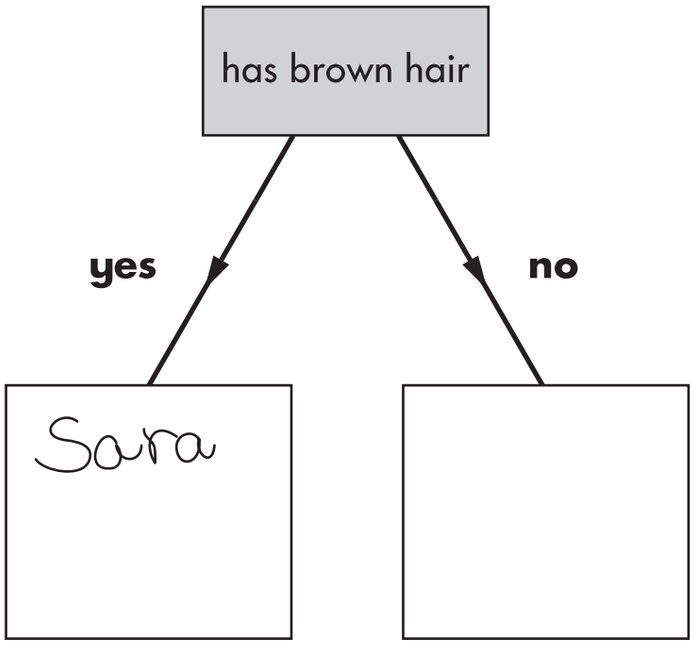

9 Anna made this table.

name	has brown hair
Sara	yes
Lee	no
Anna	no
Carl	yes

Write each child's name in the correct box to sort them.

One name is done for you.

267359 Ma KS1 L2.qxp 6/11/06 3:39 pm Page 11

10 Write numbers in the boxes to make these correct.

$$3 + \square = 8$$

$$\square + 5 = 9$$

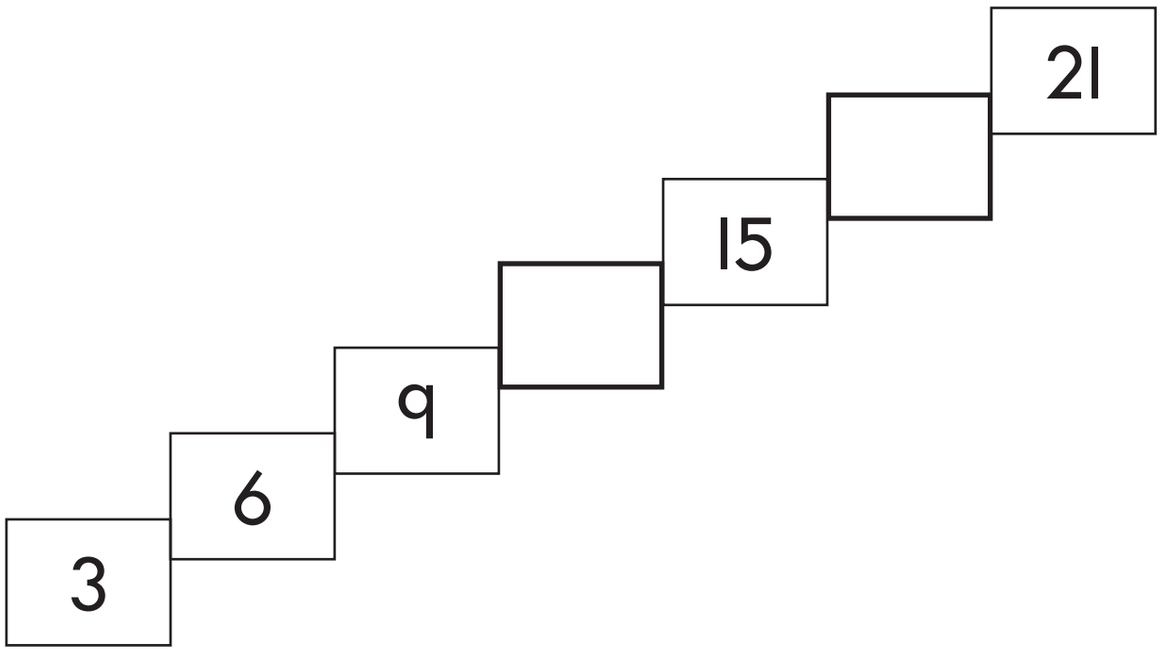

11 Write the missing numbers in this pattern.

12 This sentence is correct.

10 is less than **12** ✓

Two of these sentences are correct.

Tick (✓) them.

19 is more than **36**

28 is less than **52**

50 is more than **15**

45 is less than **23**

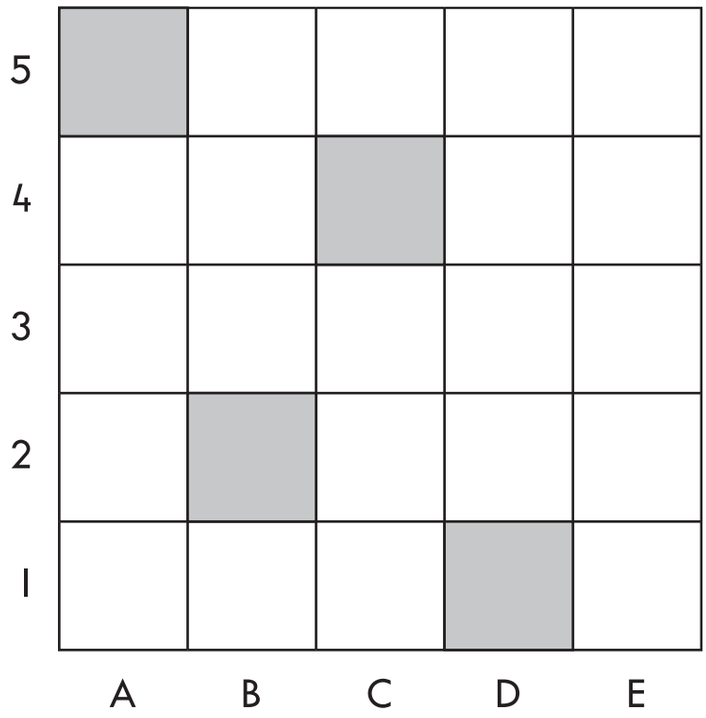

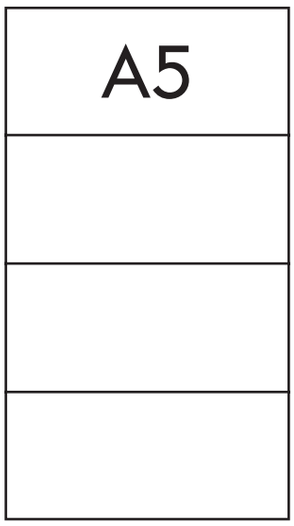

13 Look at this grid.

Some squares are grey.

Write which squares are grey.

One is done for you.

267359 Ma KS1 L2.qxp 6/11/06 3:39 pm Page 14

14 Write the answer.

$$6 \times 2 =$$

15

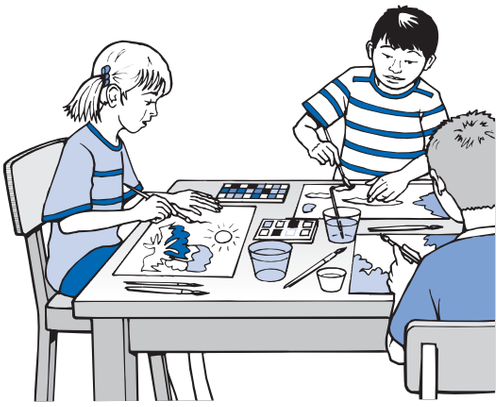

There are **29** children.

5 children are painting.

How many children are **not** painting? children

267359 Ma KS1 L2.qxp 6/11/06 3:39 pm Page 15

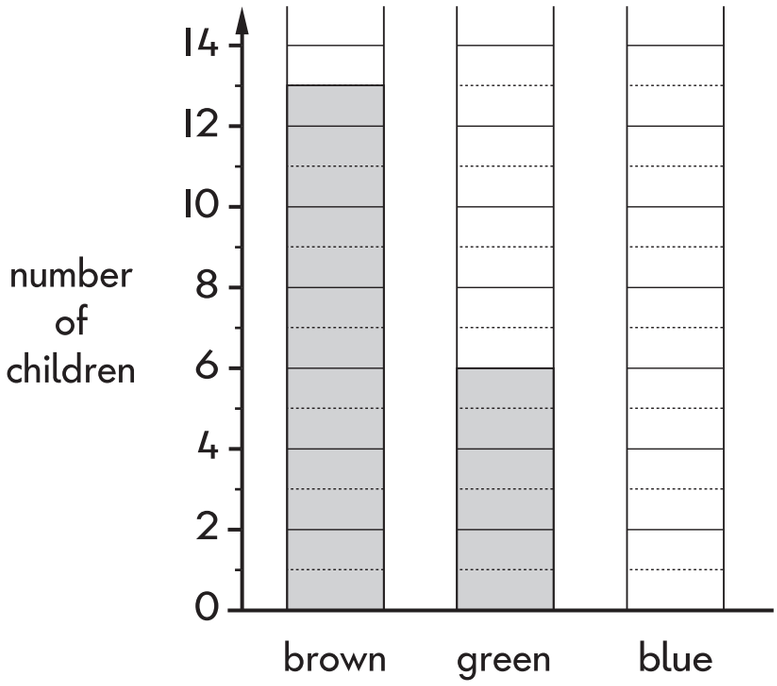

16 Class 2 make a graph.

Our eye colours

a **5** children have **blue** eyes.

Show this on the graph.

b **More** children have **brown** eyes than **green** eyes.

How many more? children

267359 Ma KS1 L2.qxp 6/11/06 3:39 pm Page 16

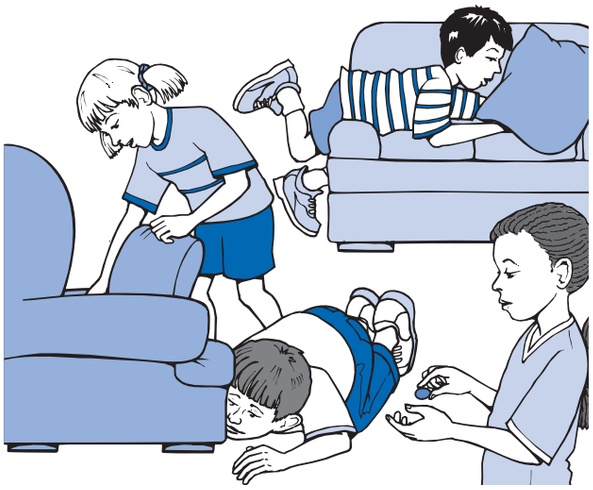

17 Anna's mum hides some chocolate eggs.

Sara finds	**10**	eggs
Carl finds	**13**	eggs
Lee finds	**11**	eggs
Anna finds	**12**	eggs

How many eggs do they find altogether?

Show how you work it out in the box.

eggs

267359 Ma KS1 L2.qxp 6/11/06 3:39 pm Page 17

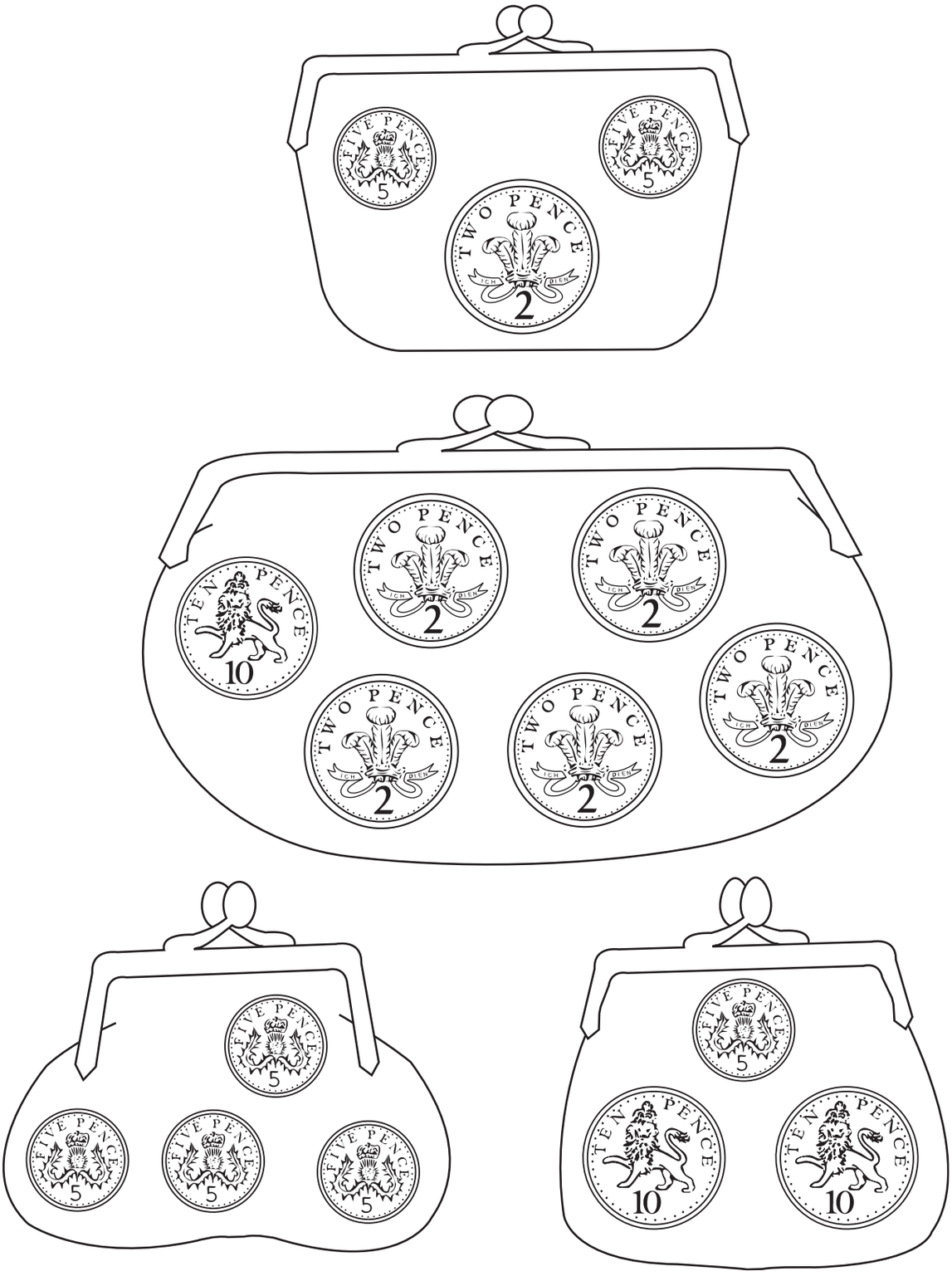

18 **Two** purses hold the **same** amount of money.

Tick (✓) them.

267359 Ma KS1 L2.qxp 6/11/06 3:39 pm Page 18

19 Lee buys **two** of these things to eat.

He spends **£1** altogether.

Tick (✓) the **two** things he buys.

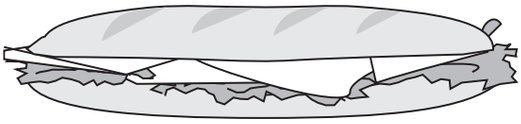

70p

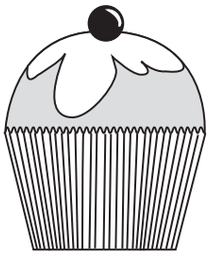

40p

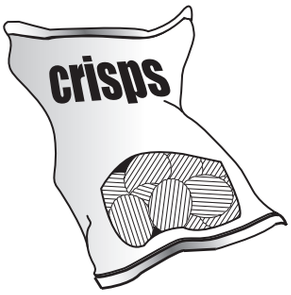

50p

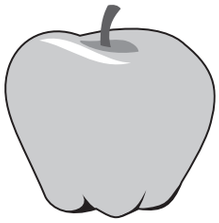

30p

267359 Ma KS1 L2.qxp 6/11/06 3:39 pm Page 19

20 Write each number in the correct box.

One is done for you.

~~33~~ 17 12 28

rounds to **10**	rounds to **20**	rounds to **30**
		33

267359 Ma KS1 L2.qxp 6/11/06 3:39 pm Page 20

21 Write the total.

$$24 + 68 =$$

22

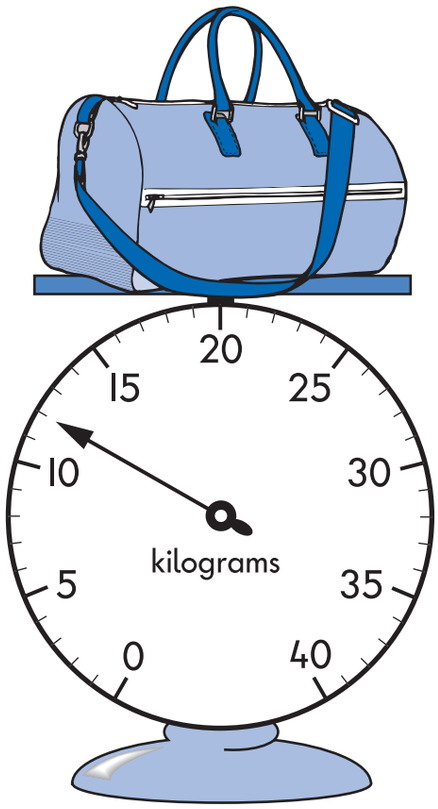

How much does the bag weigh?

kilograms

267359 Ma KS1 L2.qxp 6/11/06 3:39 pm Page 21

23 Here is a pattern of lines.

Draw the missing line in the pattern.

Use a ruler.

2 cm	
4 cm	
6 cm	
cm	
10 cm	

267359 Ma KS1 L2.qxp 6/11/06 3:39 pm Page 22

24 Write the answer.

$$75 - 43 =$$

25

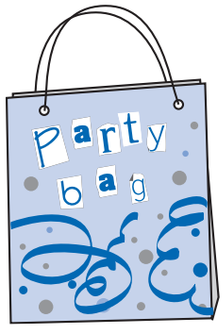

Anna has **50** pencils.

She puts **5** pencils in each party bag.

How many bags does she put pencils in?

bags

267359 Ma KS1 L2.qxp 6/11/06 3:39 pm Page 23

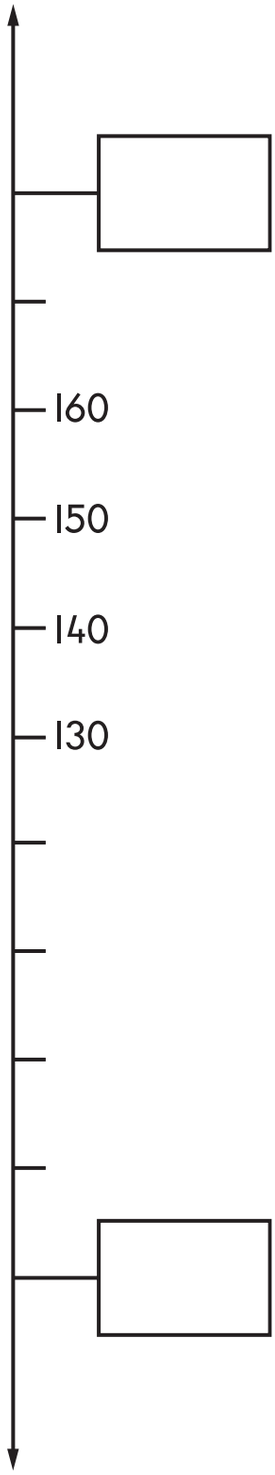

26 This number line goes up in tens.

Write the correct number in each box.

267359 Ma KS1 L2.qxp 6/11/06 3:39 pm Page 24

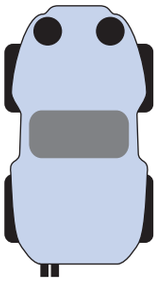

27 Look at this toy car.

Lee turns the car one quarter turn.

Tick (✓) the picture which shows how the car looks **after** the turn.

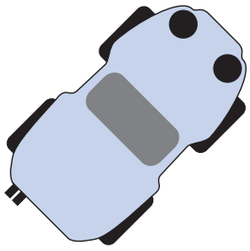

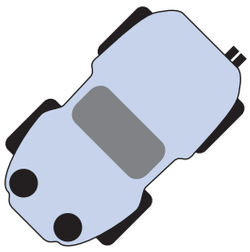

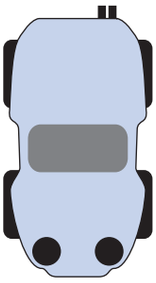

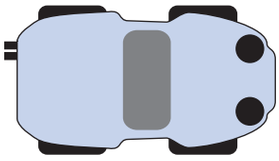

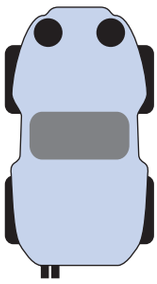

267359 Ma KS1 L2.qxp 6/11/06 3:39 pm Page 25

28 Write the missing numbers in each of these patterns.

count in steps of **2**

	39

count in steps of **5**

38	43		53

267359 Ma KS1 L2.qxp 6/11/06 3:39 pm Page 26

267359 Ma KS1 L2.qxp 6/11/06 3:39 pm Page 27

© Qualifications and Curriculum Authority 2007